Flowers **MAKE 10** Name_____

Draw more flowers to make ten. Write the number.

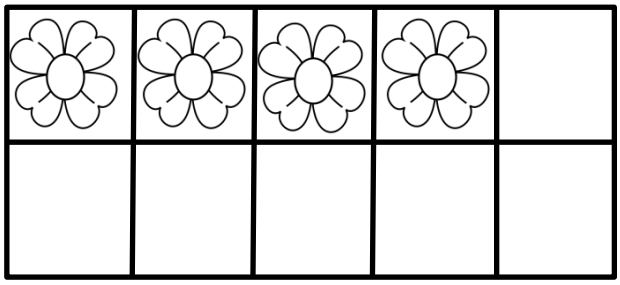

4 + ___ = 10

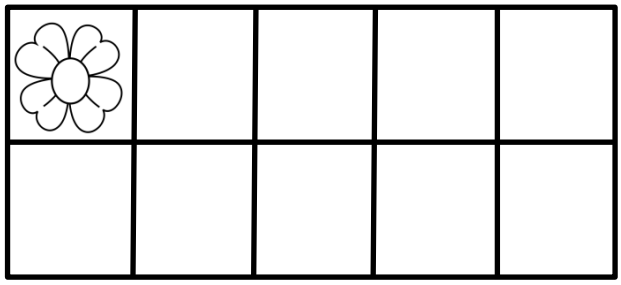

1 + ___ = 10

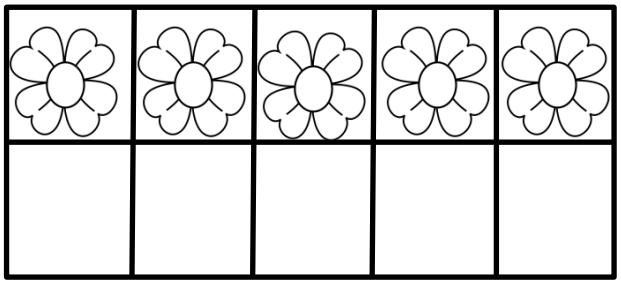

5 + ___ = 10

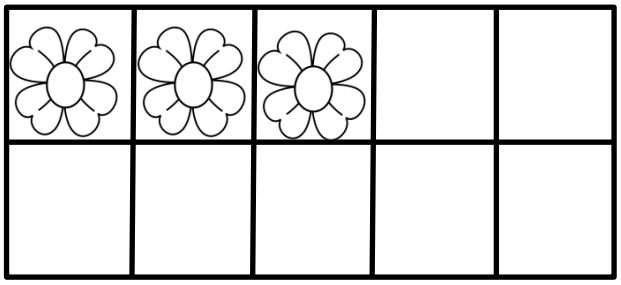

3 + ___ = 10

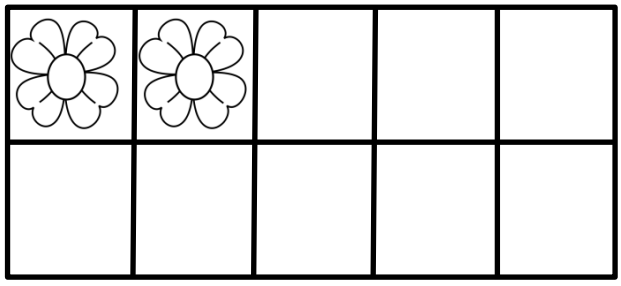

2 + ___ = 10

©ABC Helping Hands