Flower Garden

Name_____

ADDITION

Count. Write how many there are in all.

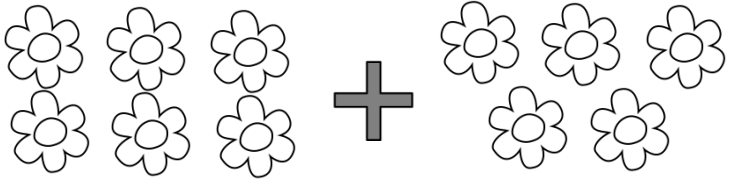

6 + 5 = _____

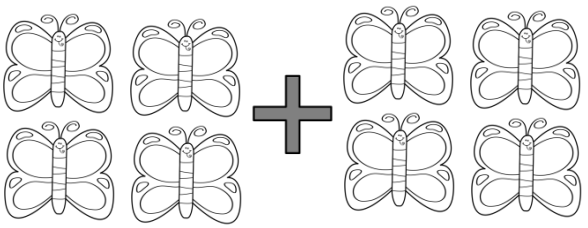

4 + 4 = _____

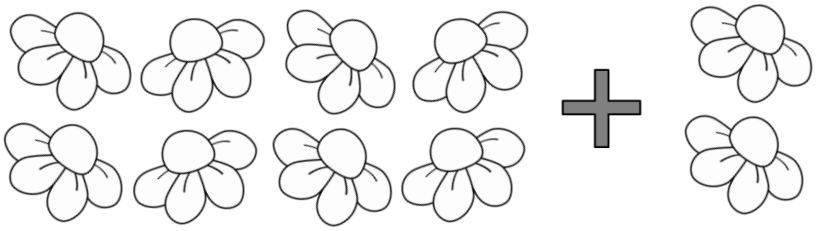

8 + 2 = _____

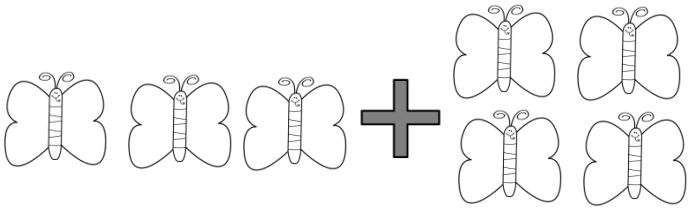

3 + 4 = _____

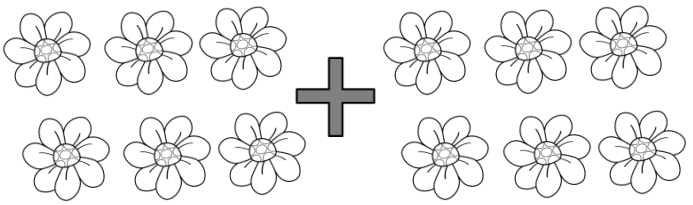

6 + 6 = _____

Graphics By Stickyfootstudio.com

©ABC Helping Hands