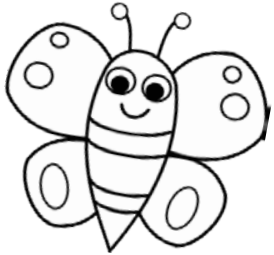

Name_____

How Many Butterflies?

Count the pictures and circle the number.

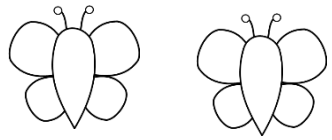 2 3 4	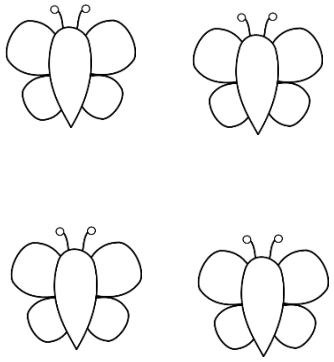 2 3 4	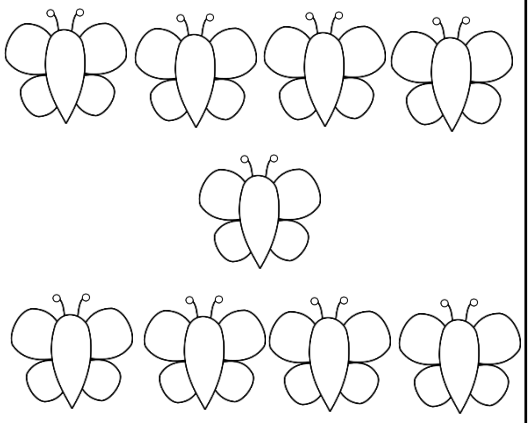 7 8 9
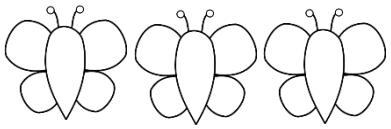 2 3 4	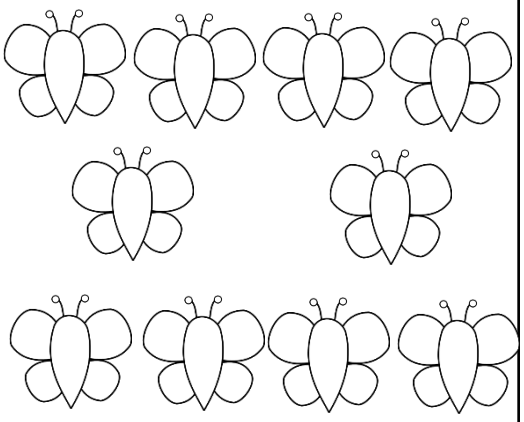 8 9 10	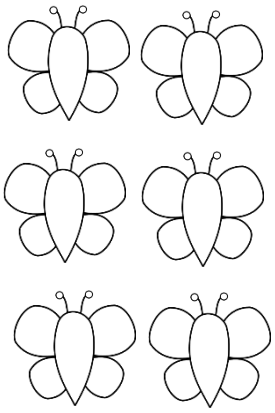 6 7 8
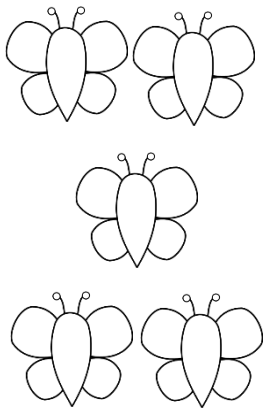 3 4 5	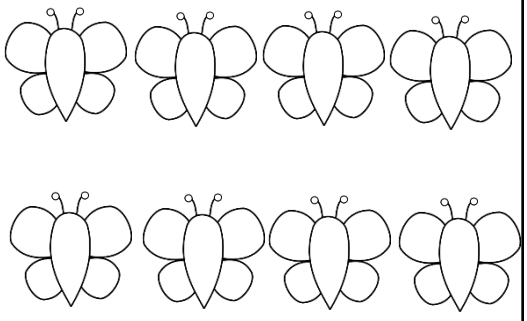 6 7 8	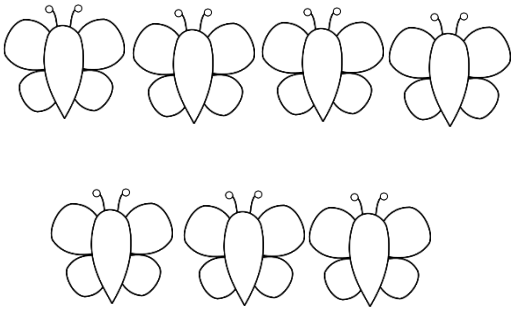 7 8 9

© Kool Kinder