Name_____

Solve the addition problems. Use the pictures for help.

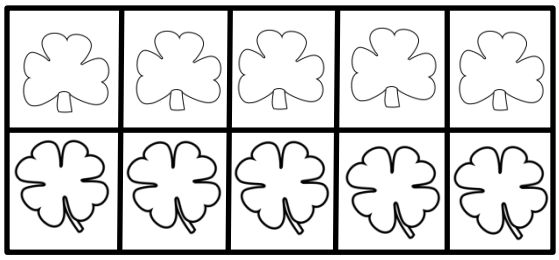

5 + 5 =

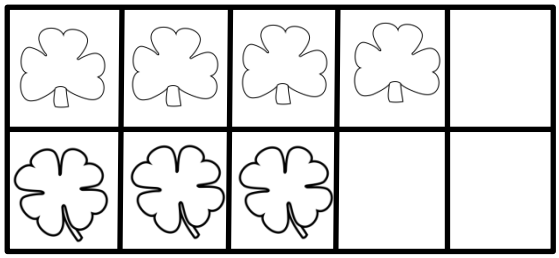

4 + 3 =

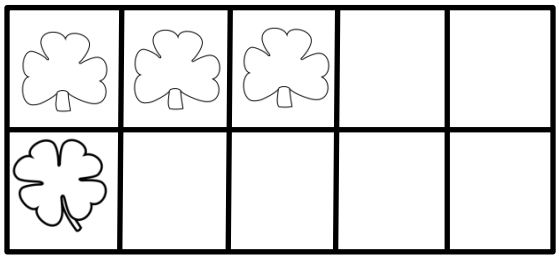

3 + 1 =

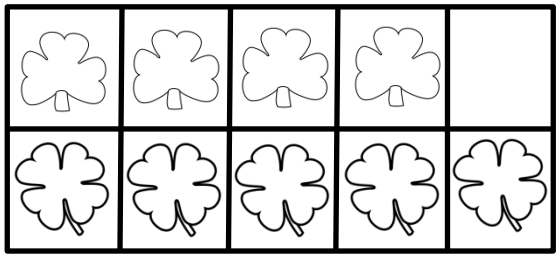

4 + 5 =

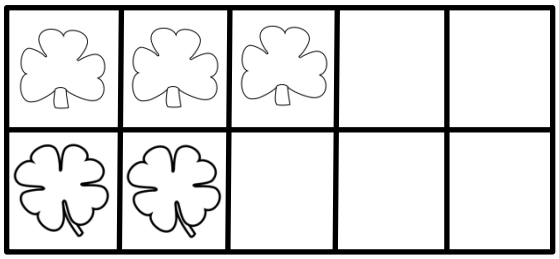

3 + 2 =

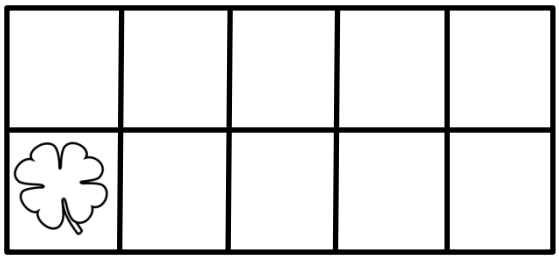

0 + 1 =

©FunClassroomCreations