Name_____

Subtract. Use the ten frames for help.

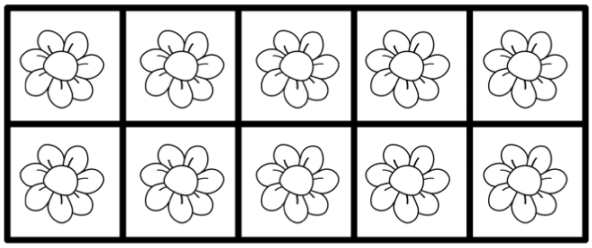

10 − 1 = ☐

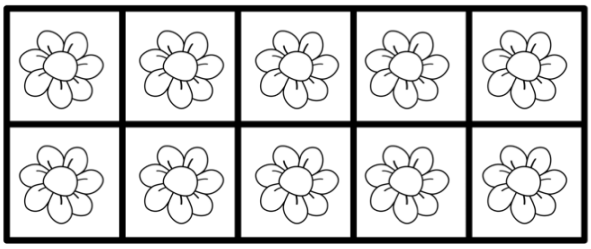

10 − 9 = ☐

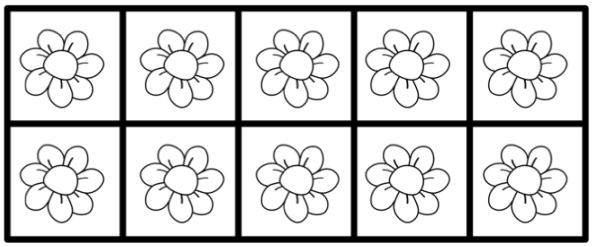

10 − 4 = ☐

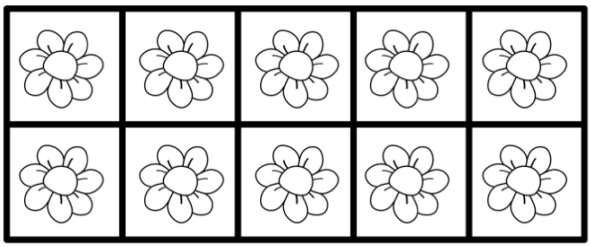

10 − 6 = ☐

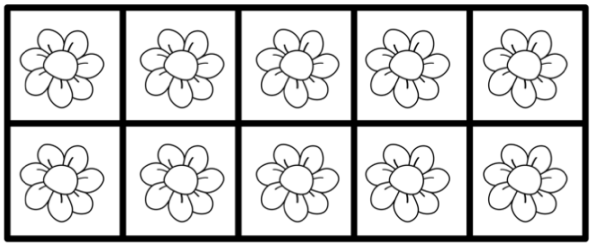

10 − 2 = ☐

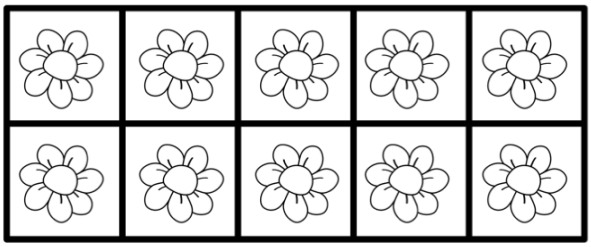

10 − 8 = ☐

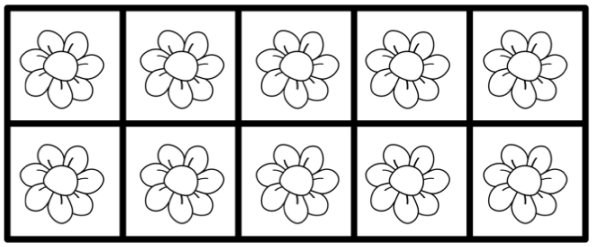

10 − 5 = ☐

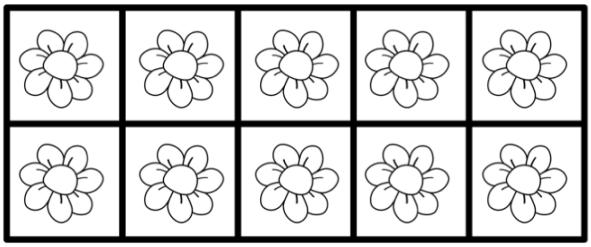

10 − 7 = ☐

© Crazy About Learning

Graphics

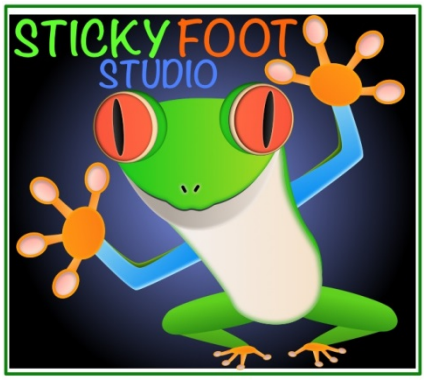

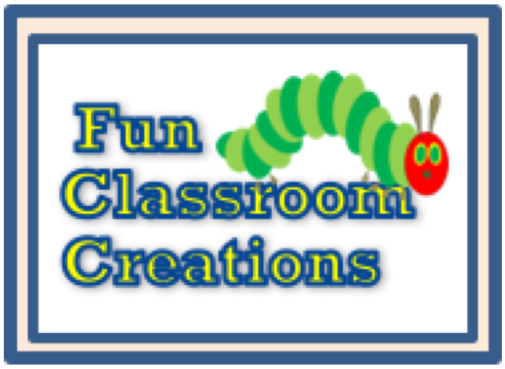