Name_____

Solve the addition problems. Use the pictures for help.

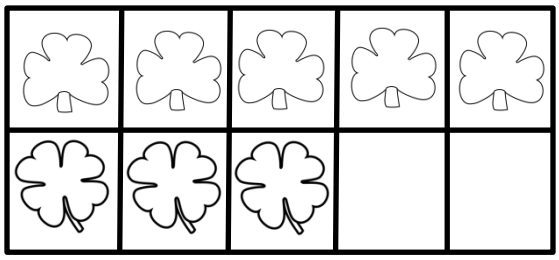

5 + 3 =

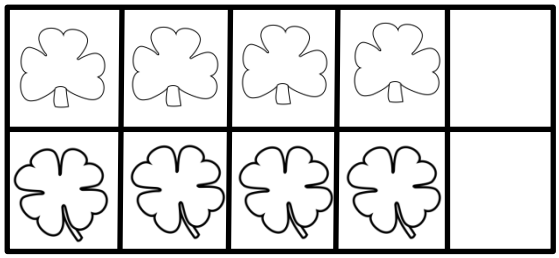

4 + 4 =

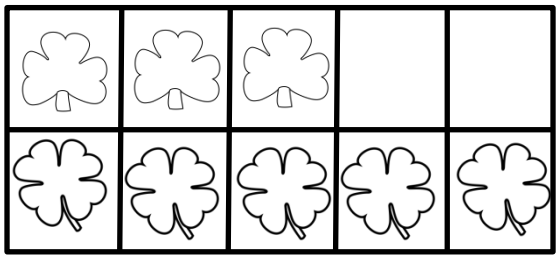

3 + 5 =

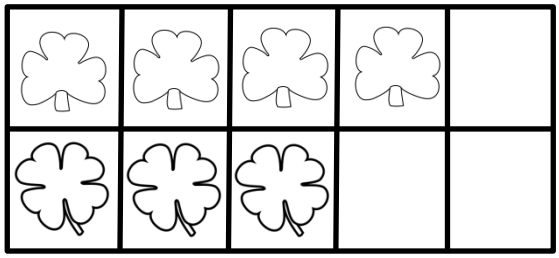

4 + 3 =

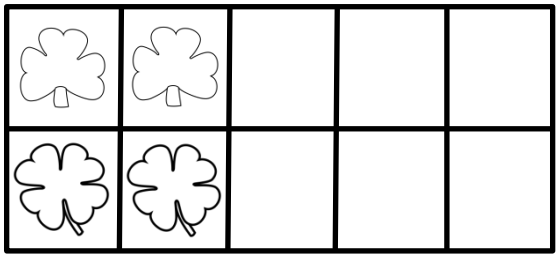

2 + 2 =

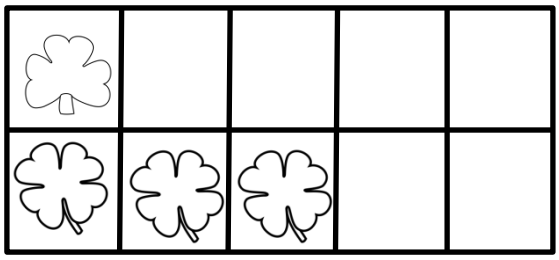

1 + 3 =

©FunClassroomCreations