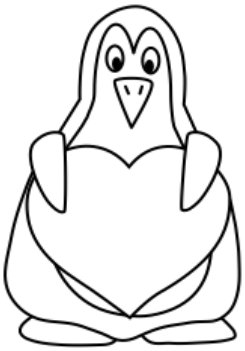

Name_____ Date_____

Valentine's Day

Numbers Bonds 1-20

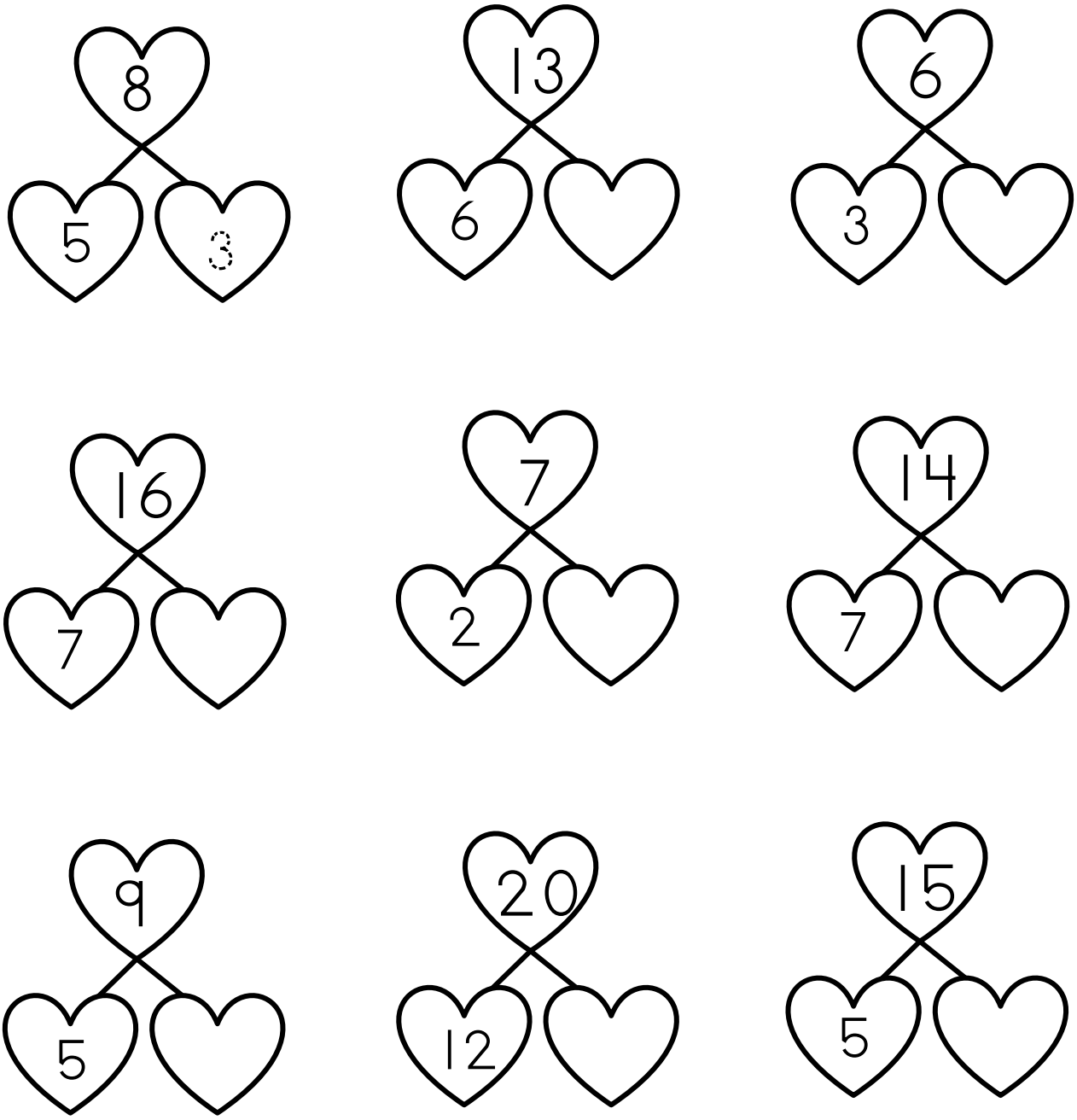

Complete the number bonds.

© Crazy About Learning

Graphics

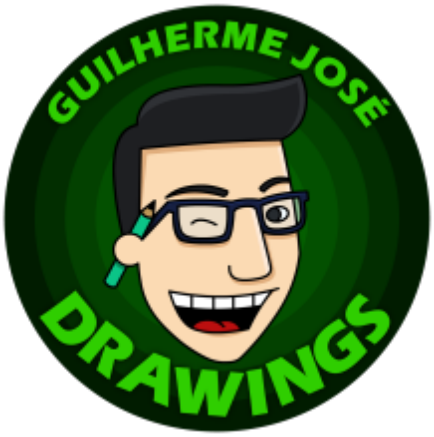

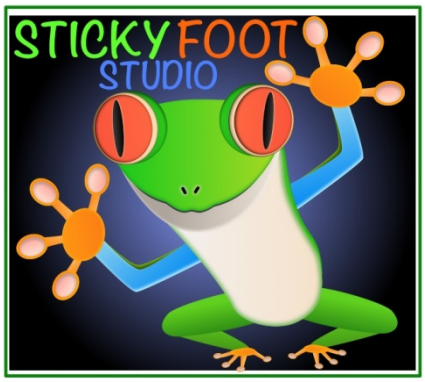

And also http://edu-clips.com

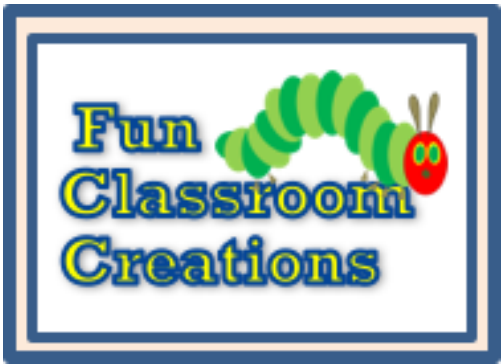